Tæl figurer - Påske Navn:_____ Klasse:_____

Tæl og skriv hvor mange af hver figur som findes i billederne herunder.

A

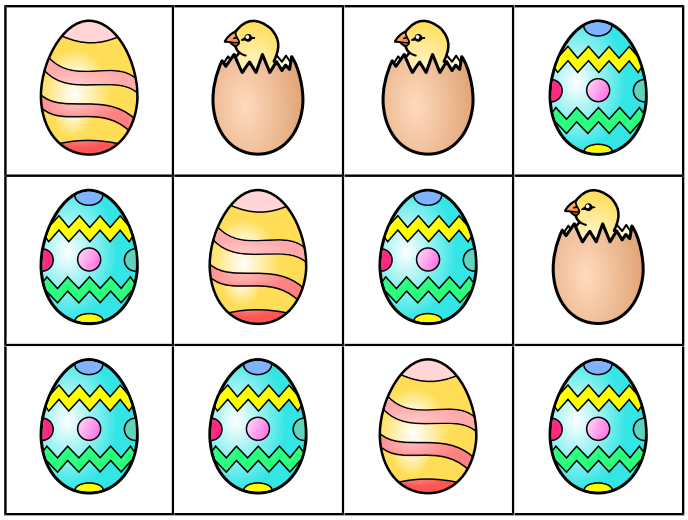

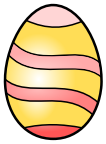

= _____

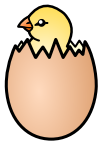

= _____

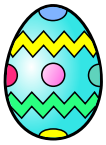

= _____

B

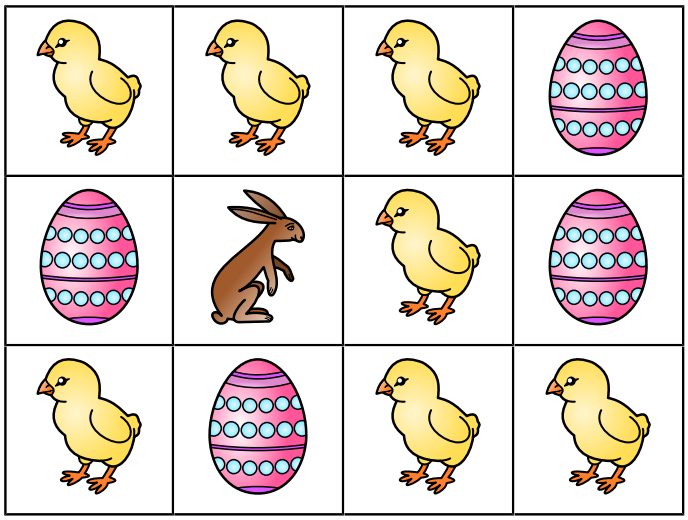

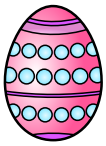

= _____

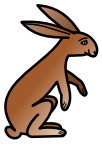

= _____

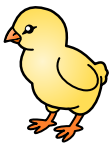

= _____

C

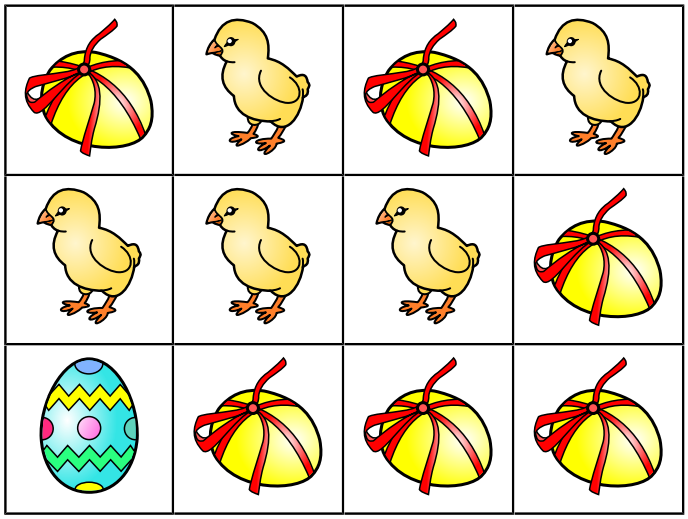

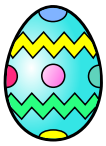

= _____

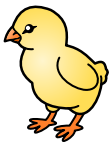

= _____

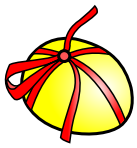

= _____

Tæl figurer - Påske Lærer:_____ Dato:_____ Klasse:_____

Tæl og skriv hvor mange af hver figur som findes i billederne herunder.

A

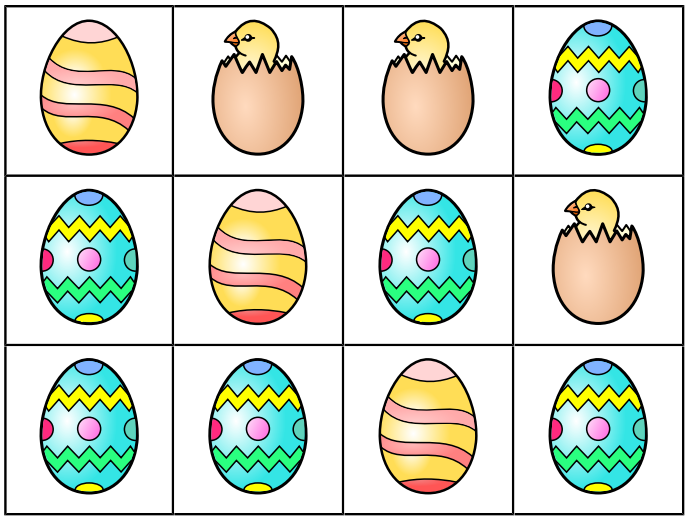

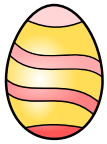

= 3

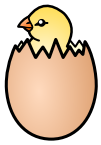

= 3

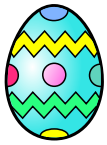

= 6

B

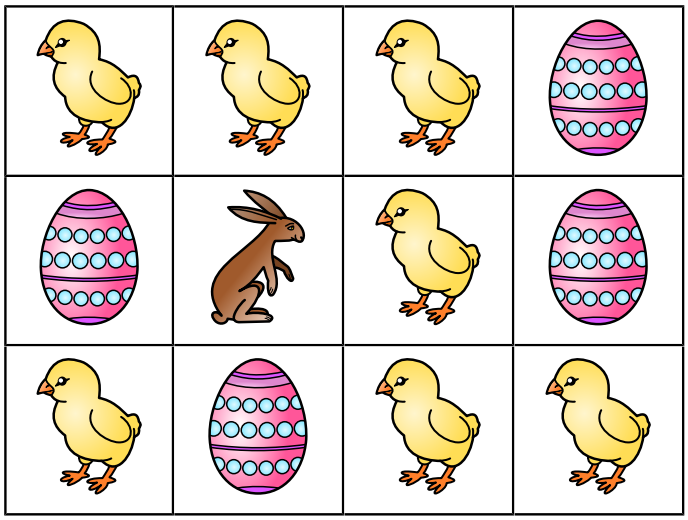

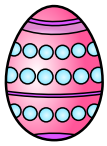

= 4

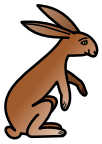

= 1

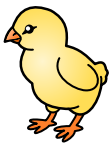

= 7

C

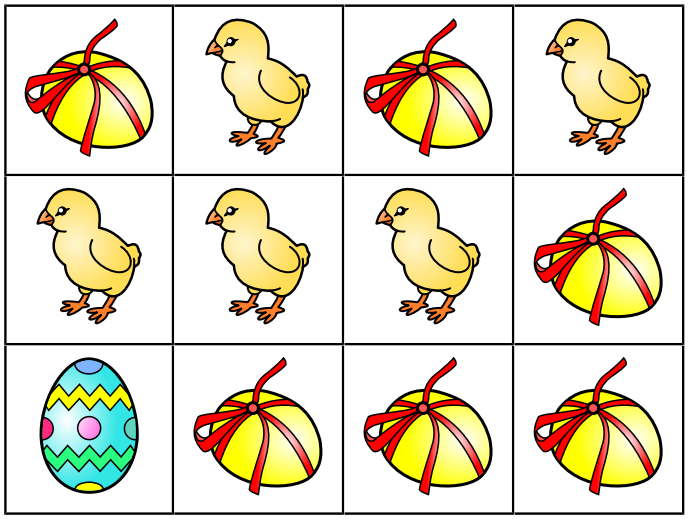

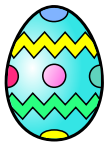

= 1

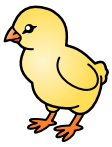

= 5

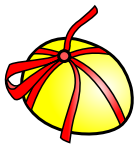

= 6