Tæl figurer - Påske Navn:_____ Klasse:_____

Tæl og skriv hvor mange af hver figur som findes i billederne herunder.

A

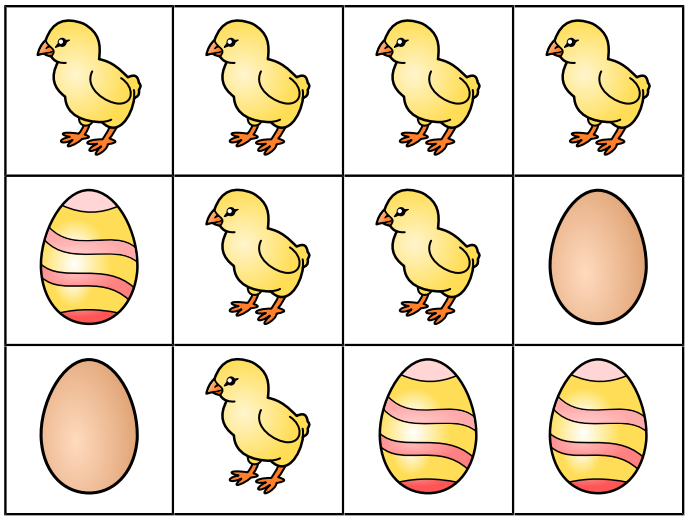

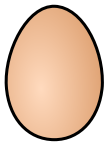

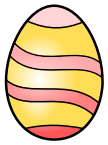

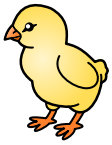

B

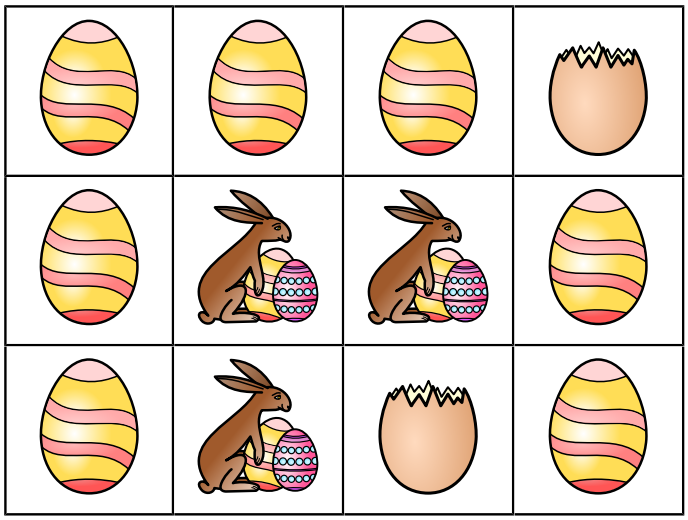

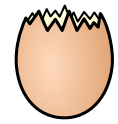

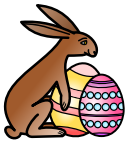

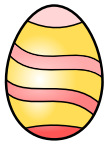

C

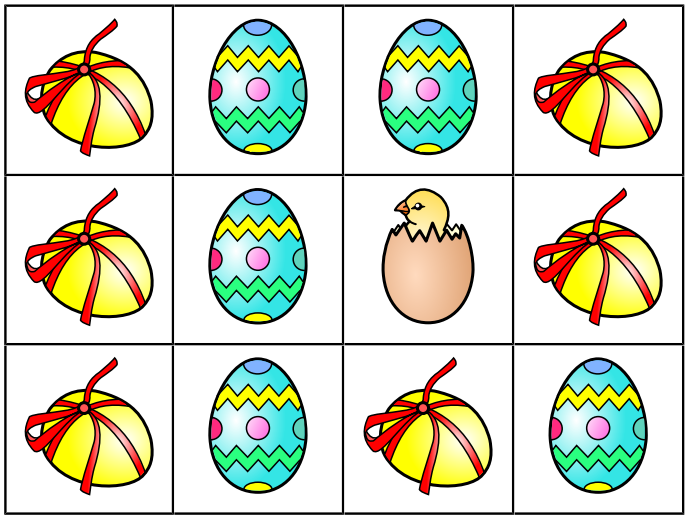

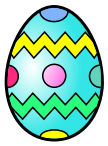

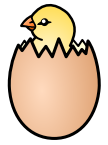

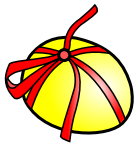

Tæl figurer - Påske Lærer:_____ Dato:_____ Klasse:_____

Tæl og skriv hvor mange af hver figur som findes i billederne herunder.

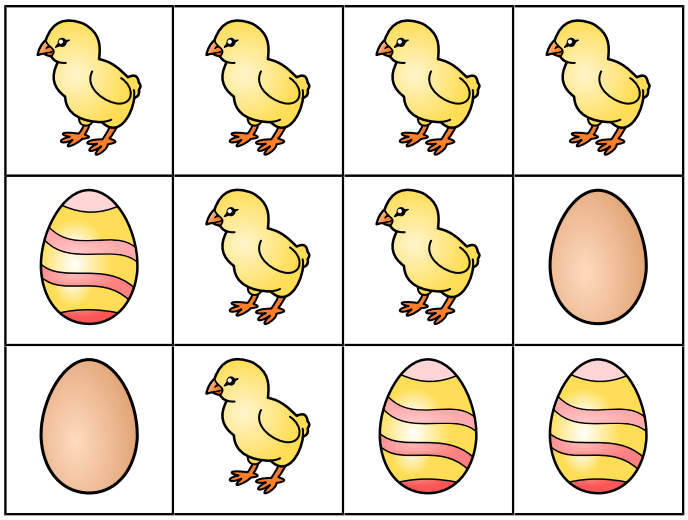

A

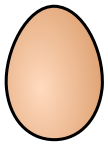 = 2

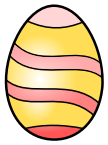 = 3

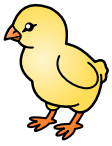 = 7

B

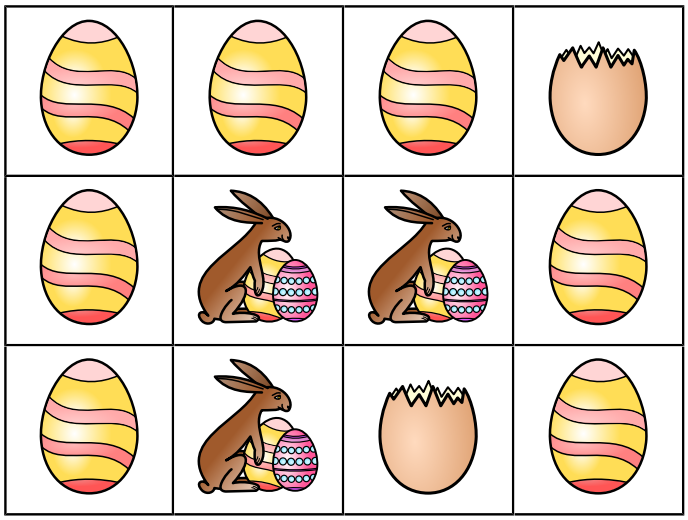

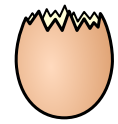 = 2

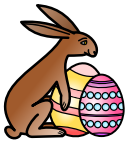 = 3

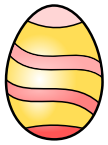 = 7

C

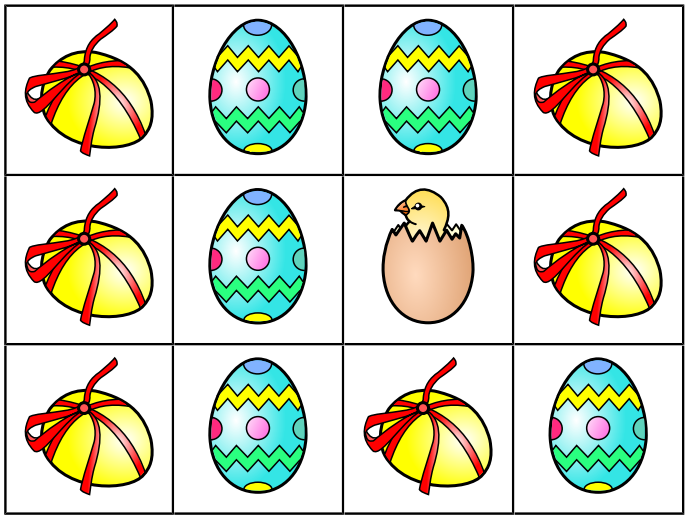

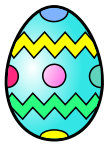 = 5

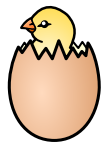 = 1

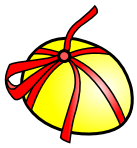 = 6