Tæl figurer - Påske 2 Navn:_____ Klasse:_____

Tæl og skriv hvor mange af hver figur som findes i billederne herunder.

A

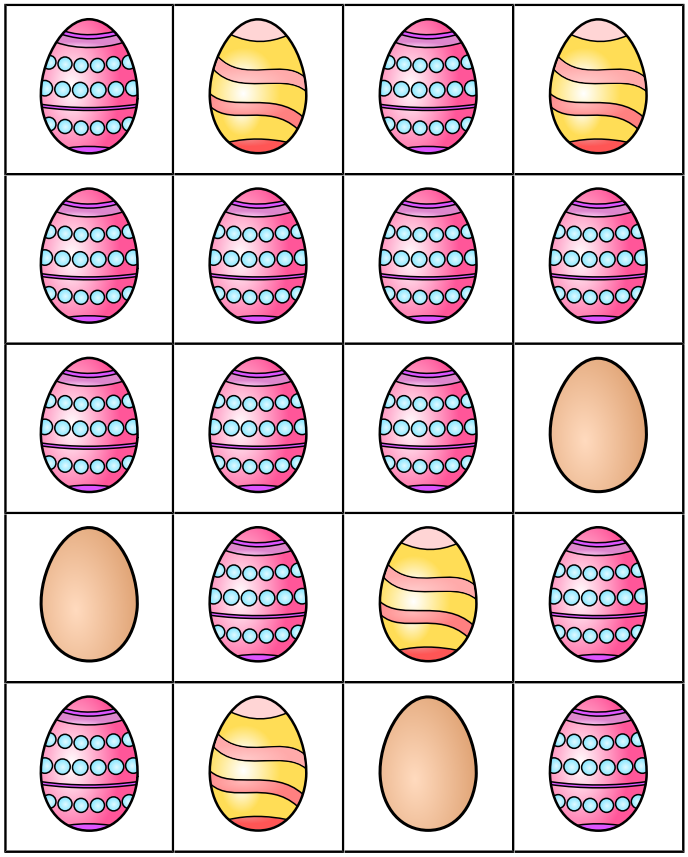

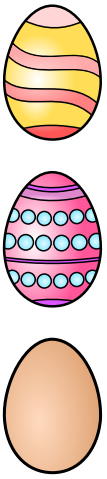

= _____

= _____

= _____

B

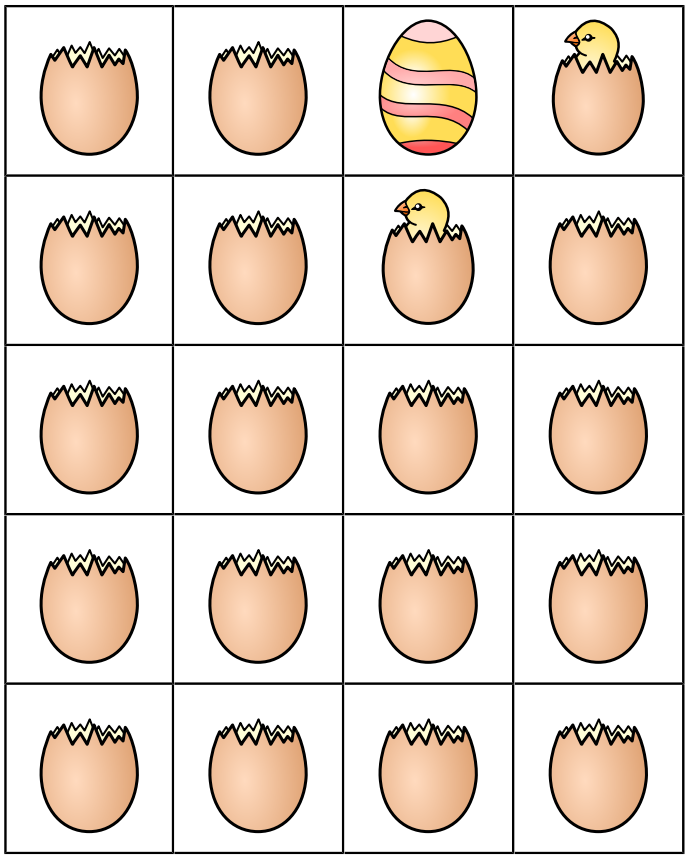

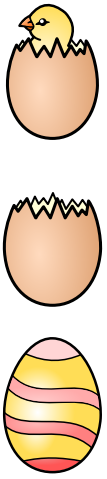

= _____

= _____

= _____

Tæl figurer - Påske 2 Lærer:_____ Dato:_____ Klasse:_____

Tæl og skriv hvor mange af hver figur som findes i billederne herunder.

A

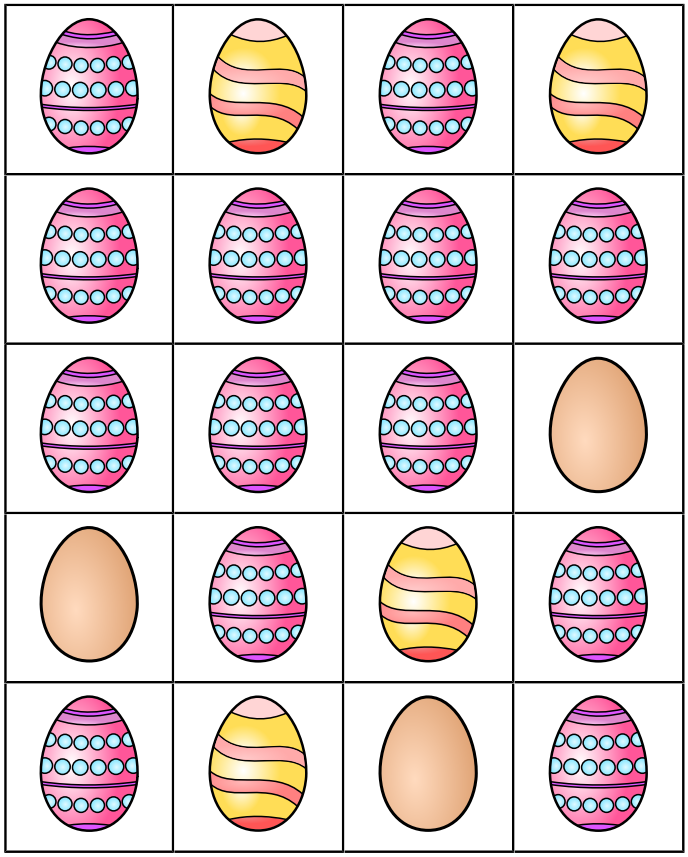

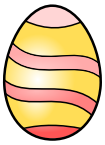 = 4

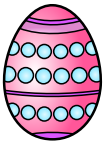 = 13

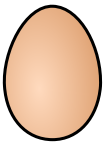 = 3

B

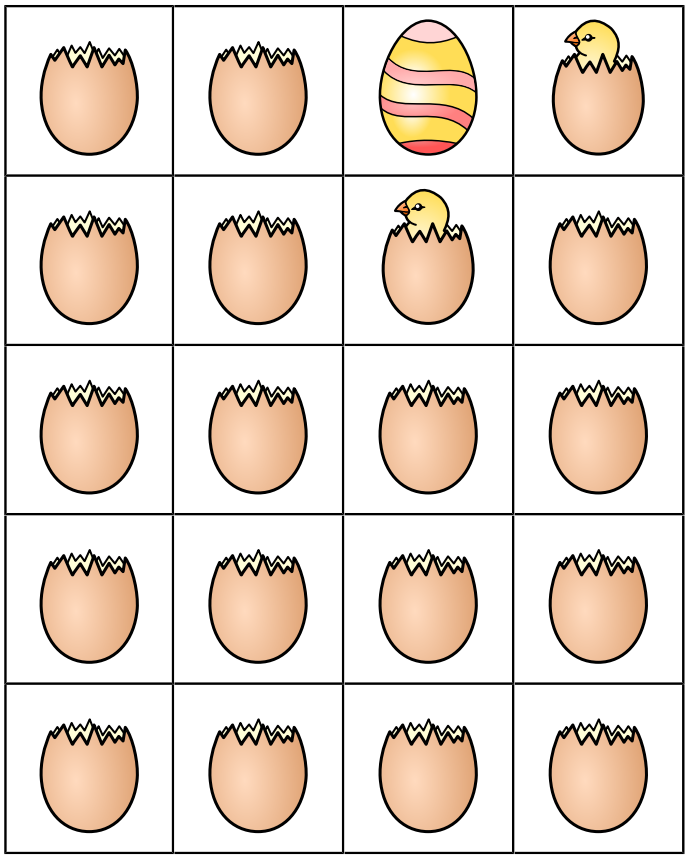

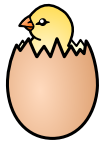 = 2

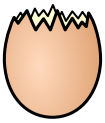 = 17

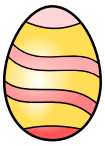 = 1