Tæl figurer - Påske 2 Navn:_____ Klasse:_____

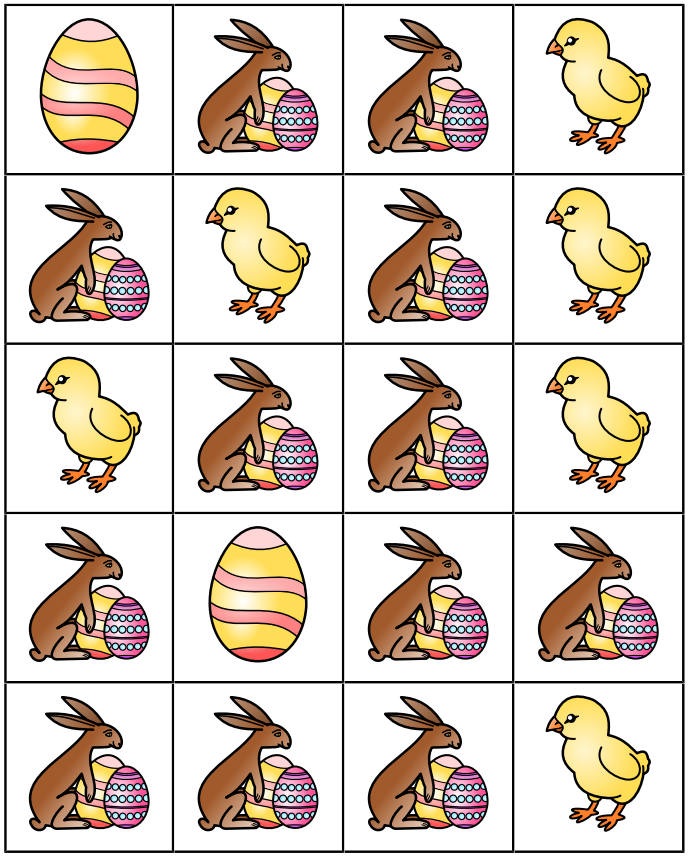

Tæl og skriv hvor mange af hver figur som findes i billederne herunder.

A

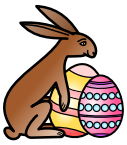 = _____

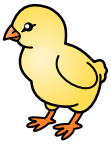 = _____

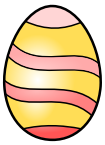 = _____

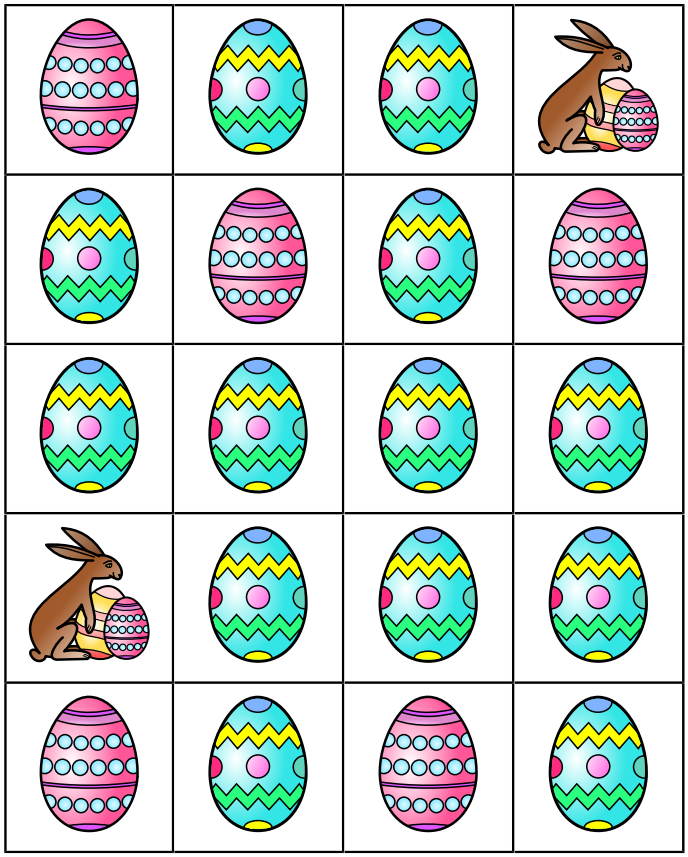

B

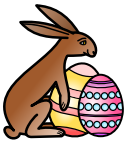 = _____

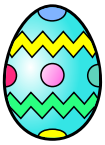 = _____

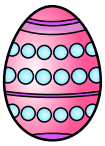 = _____

Tæl figurer - Påske 2 Lærer:_____ Dato:_____ Klasse:_____

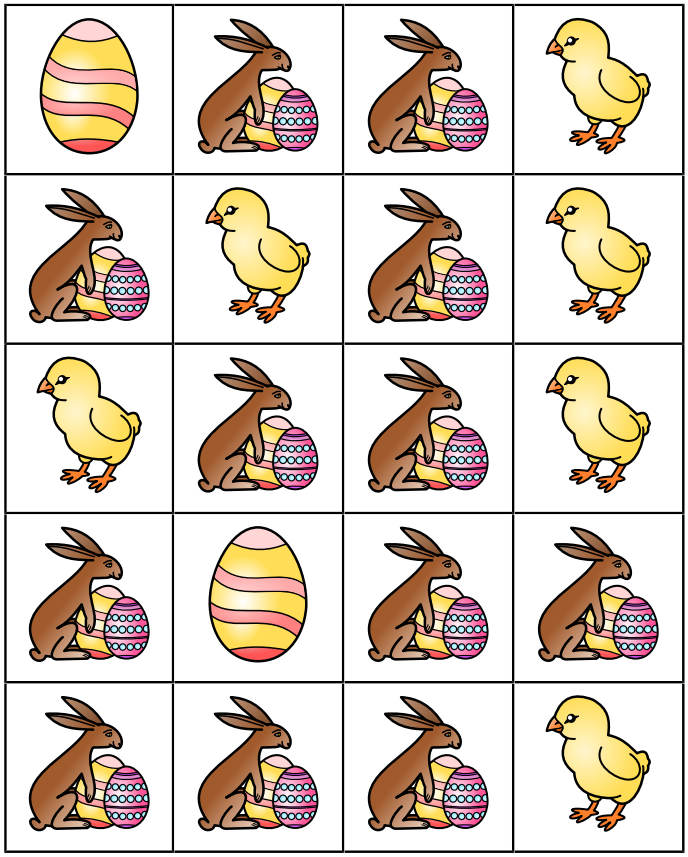

Tæl og skriv hvor mange af hver figur som findes i billederne herunder.

A

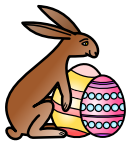 = 12

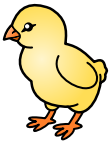 = 6

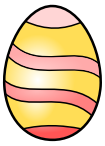 = 2

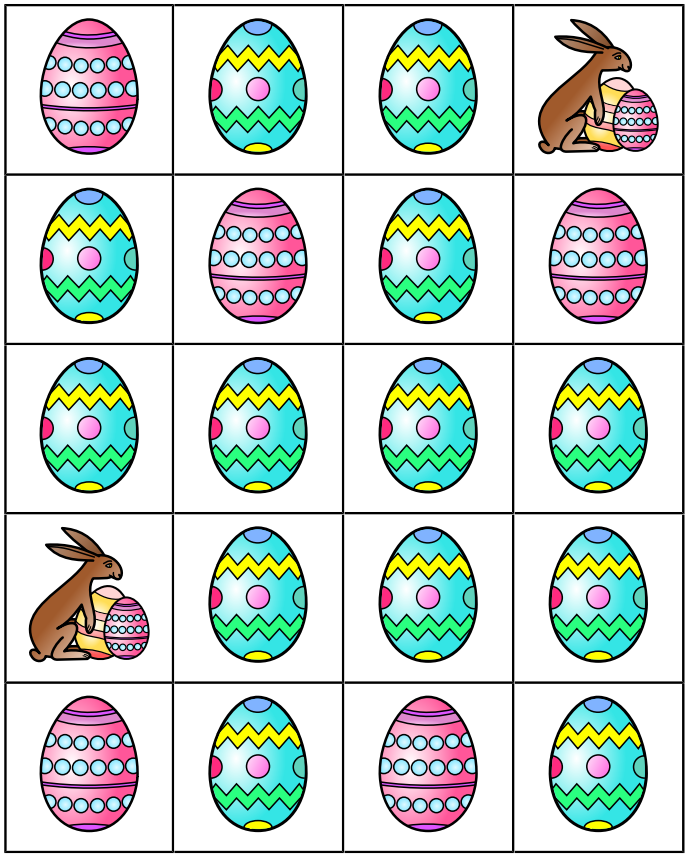

B

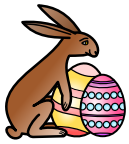 = 2

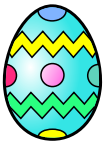 = 13

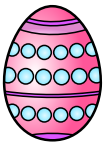 = 5