Tæl figurer - Påske 2 Navn:_____ Klasse:_____

Tæl og skriv hvor mange af hver figur som findes i billederne herunder.

A

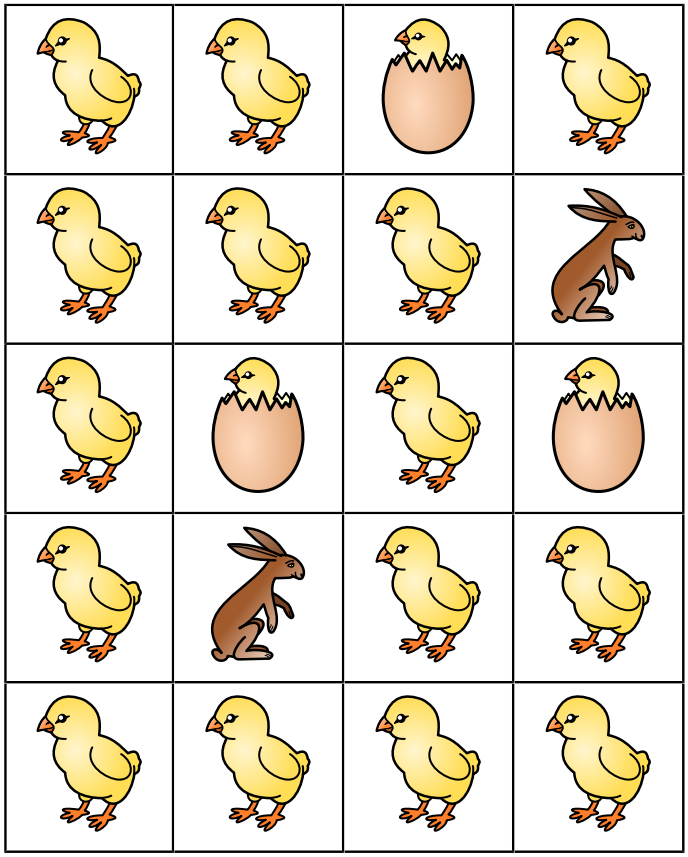

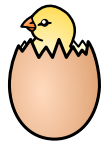 = _____

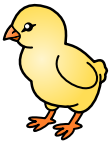 = _____

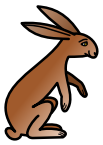 = _____

B

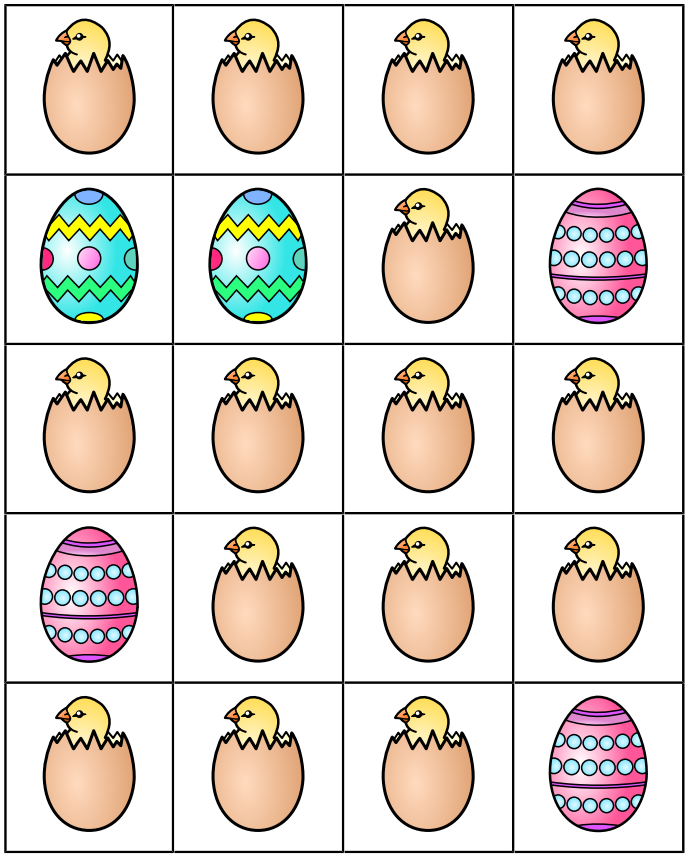

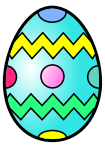 = _____

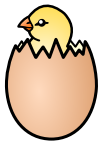 = _____

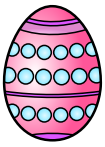 = _____

Tæl figurer - Påske 2 Lærer:_____ Dato:_____ Klasse:_____

Tæl og skriv hvor mange af hver figur som findes i billederne herunder.

A

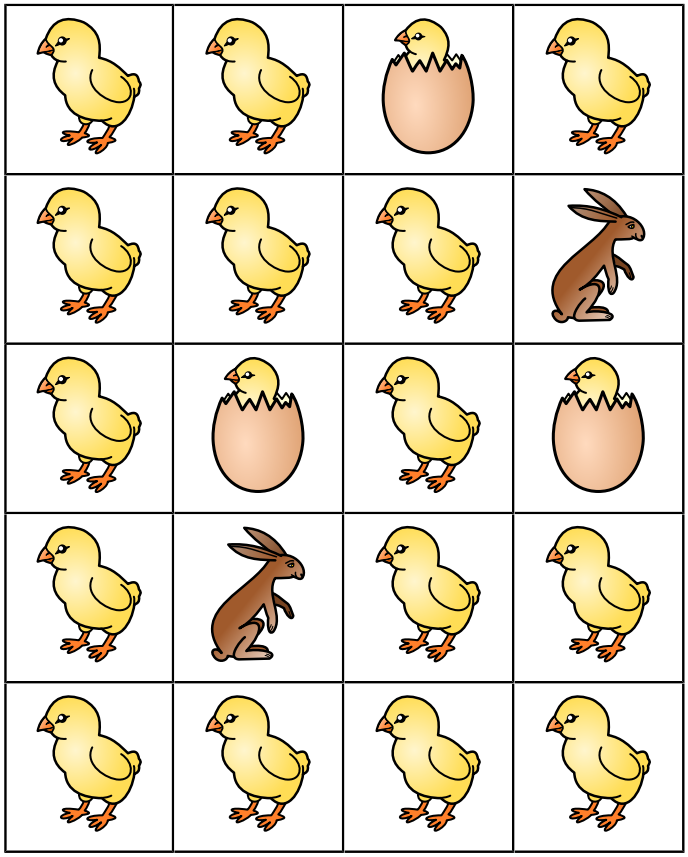

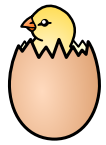 = 3

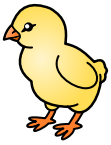 = 15

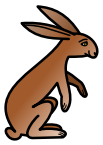 = 2

B

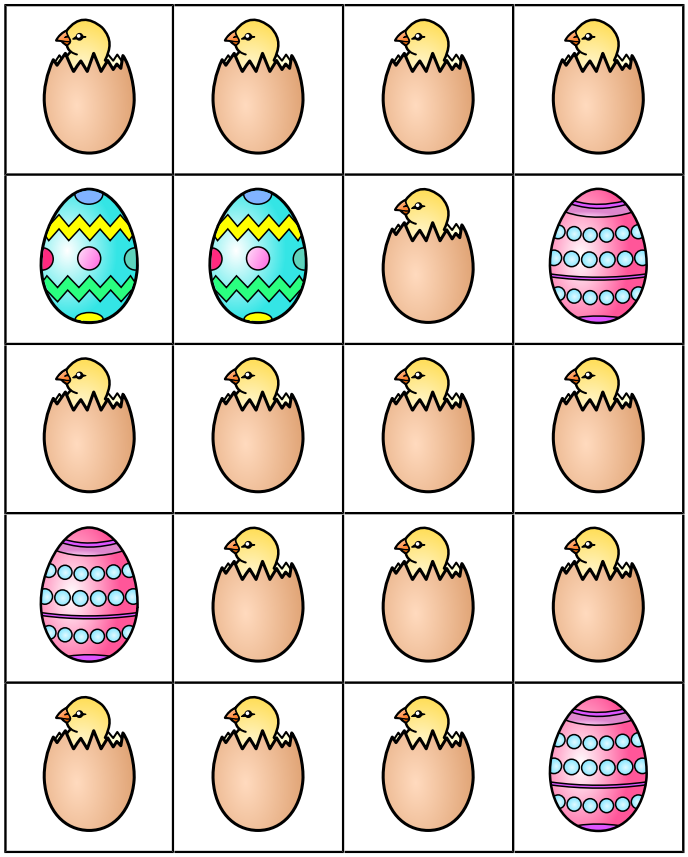

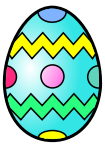 = 2

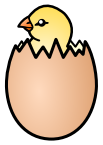 = 15

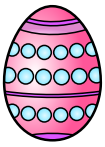 = 3