Klip begge figurer ud. Lim løsningen (med stregerne) bag på opgaven. Laminér derefter papiret og klip til.

Hvad er klokken?

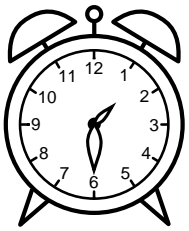

02:00

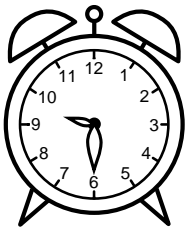

09:30

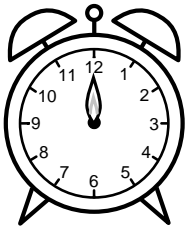

01:30

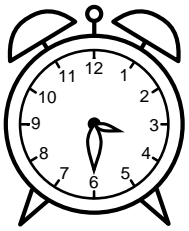

12:00

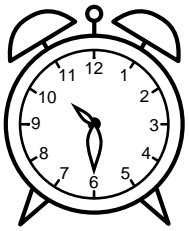

03:30

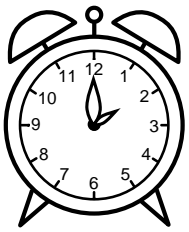

10:30

OP

NED